1)

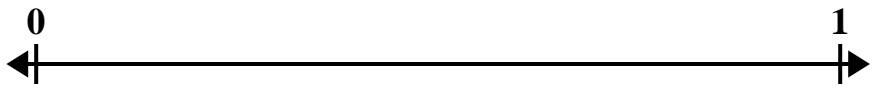

Partition into 2 equal pieces and label each partition.

2)

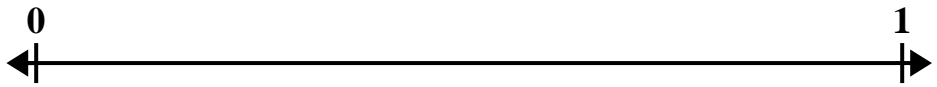

Partition into 8 equal pieces and label each partition.

3)

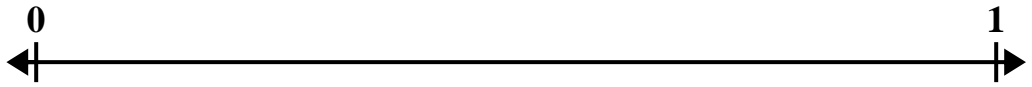

Partition into 6 equal pieces and label each partition.

4)

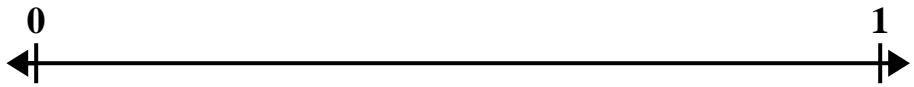

Partition into 4 equal pieces and label each partition.

5)

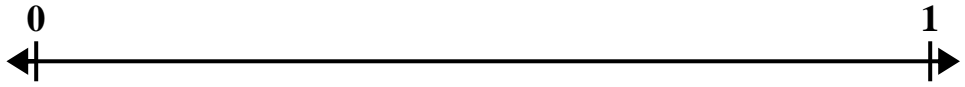

Partition into 3 equal pieces and label each partition.

1-5	80	60	40	20	0

1)

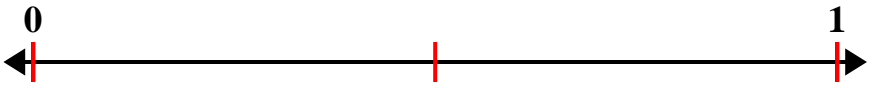

Partition into 2 equal pieces and label each partition.

2)

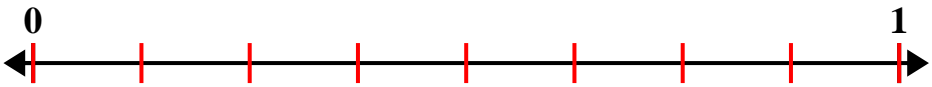

Partition into 8 equal pieces and label each partition.

3)

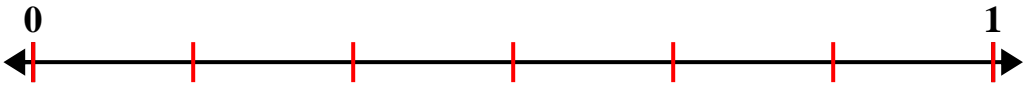

Partition into 6 equal pieces and label each partition.

4)

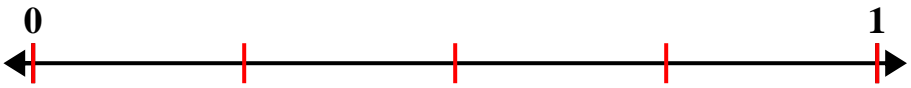

Partition into 4 equal pieces and label each partition.

5)

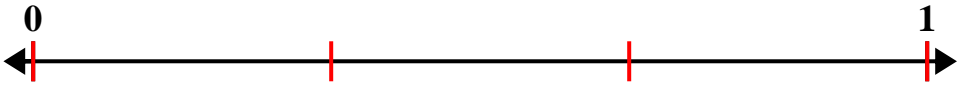

Partition into 3 equal pieces and label each partition.

1-5	80	60	40	20	0

1)

2)

3)

4)

5)

1-5	80	60	40	20	0